Name _____ P 63

Use with text page 157.

# Problem Solving: Making a Table

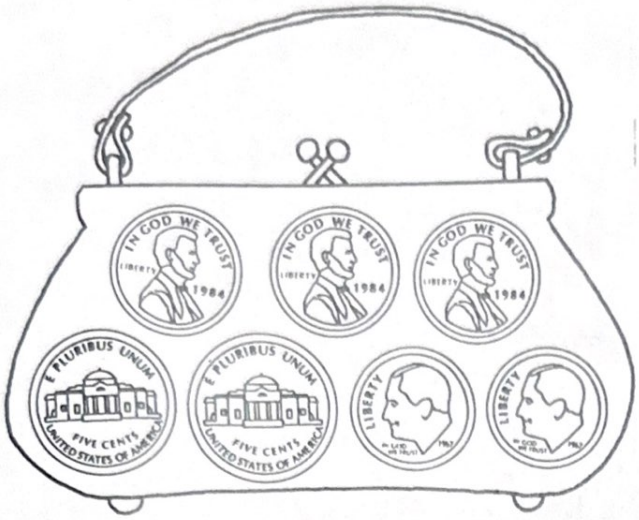

| | | |
|---|---|---|
| 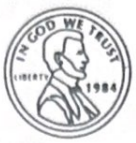 | 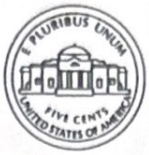 | 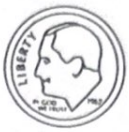 |
| 3 | 2 | 2 |

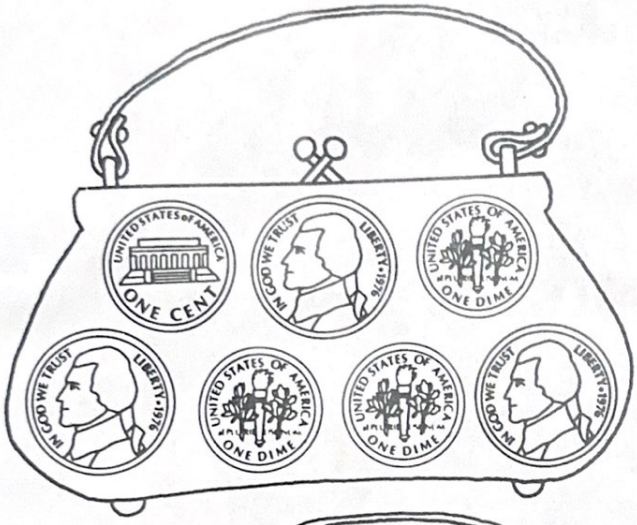

| | | |
|---|---|---|
| 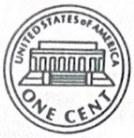 | 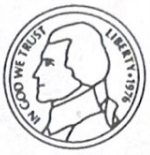 | 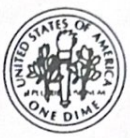 |
| | | |

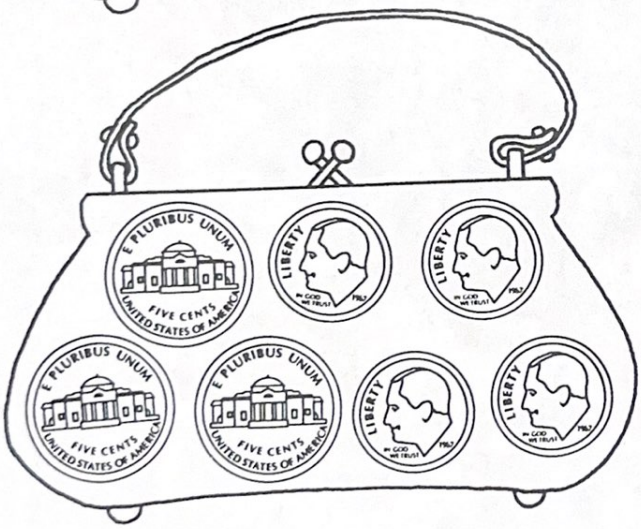

| | | |
|---|---|---|
| 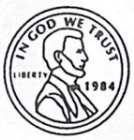 | 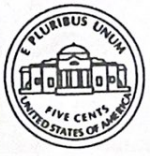 | 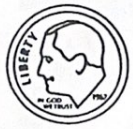 |
| | | |

© Silver Burdett Company

Count how many of each kind of coin.
Write the number of each in the table.

mini 28

Name _____

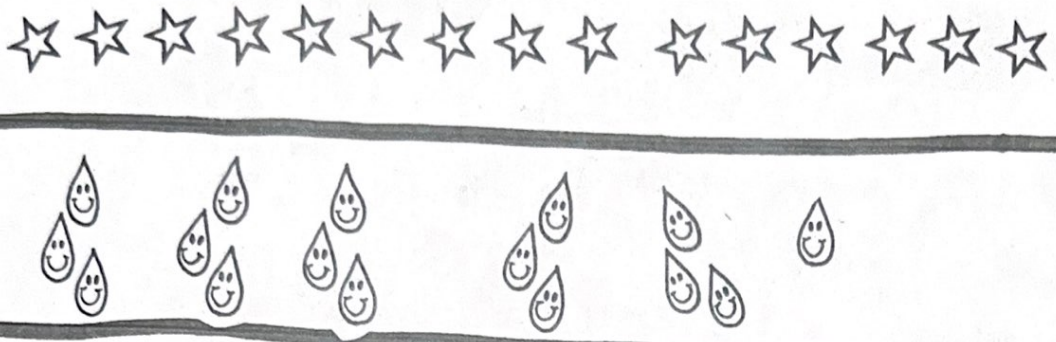

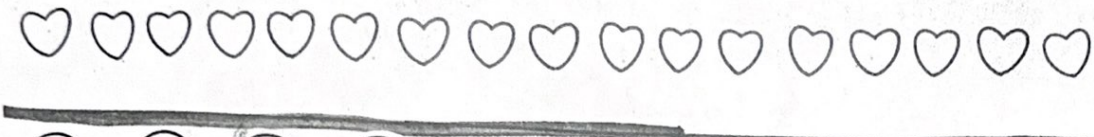

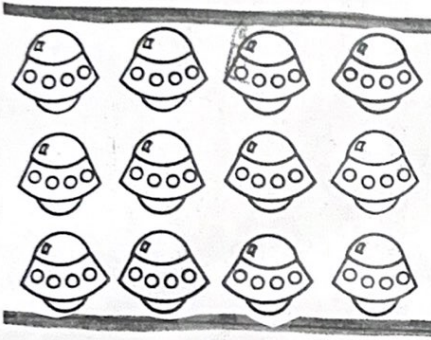

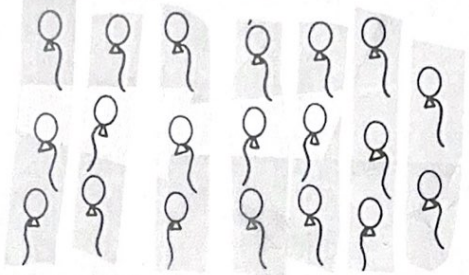

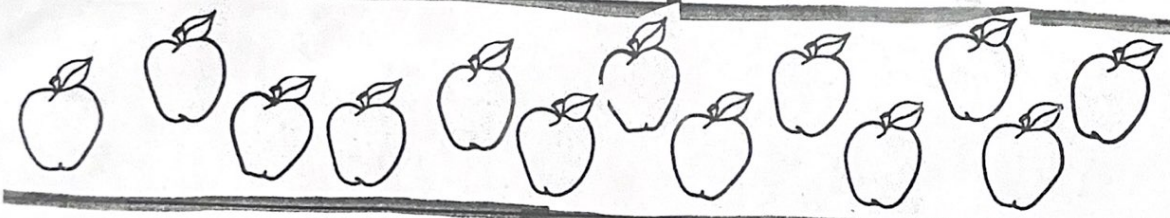

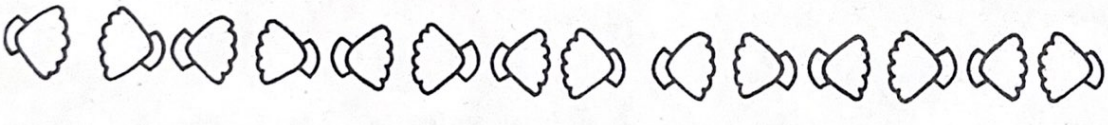

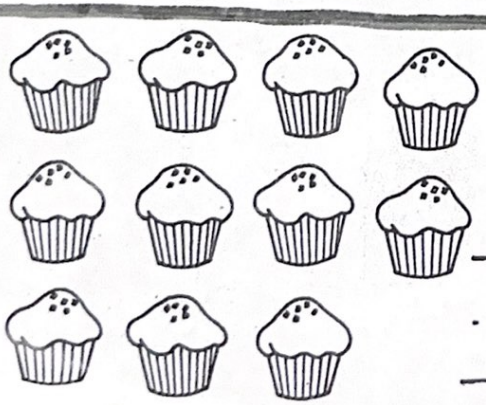

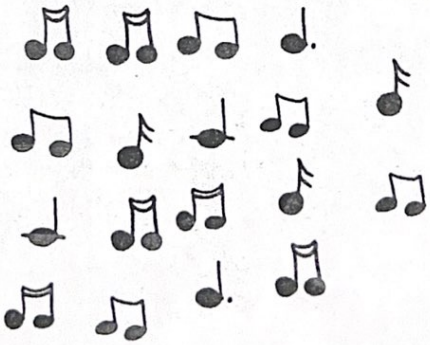