Name →

Write 4 more on each line.

Name →

* not S or 5 or 5

5

* not b or 6

6

* not 7 or 7

7

5

6

Name

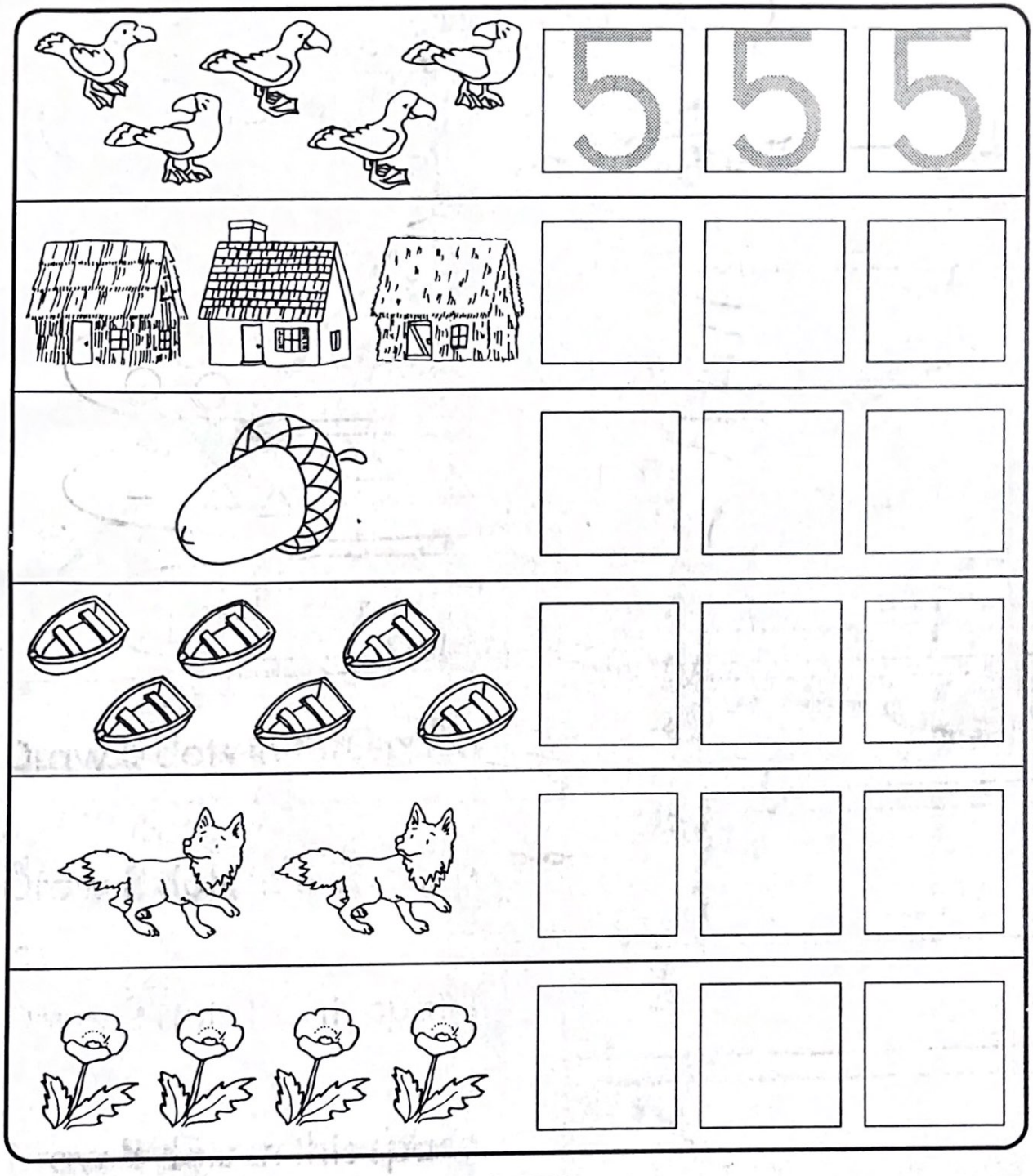

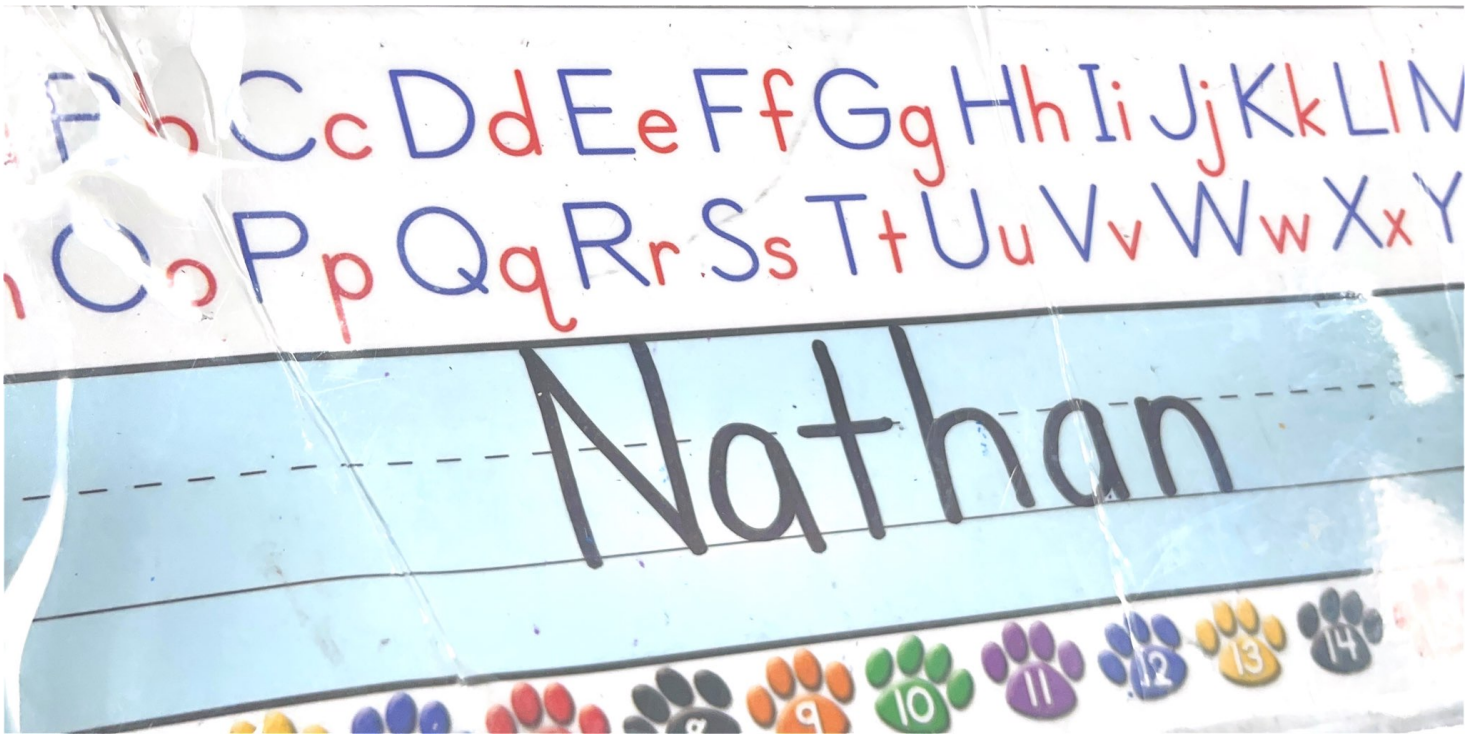

Count the objects.
Write the number that tells how many.

Cc Dd Ee Ff Gg Hh Ii Jj Kk Ll
Pp Qq Rr Ss Tt Uu Vv Ww Xx
Nathan

Name

Trace the numbers.
Write the missing numbers.

1	2	3	4	5	☐
1	☐	3	☐	5	6
☐	2	☐	4	☐	☐
☐	☐	3	☐	5	☐

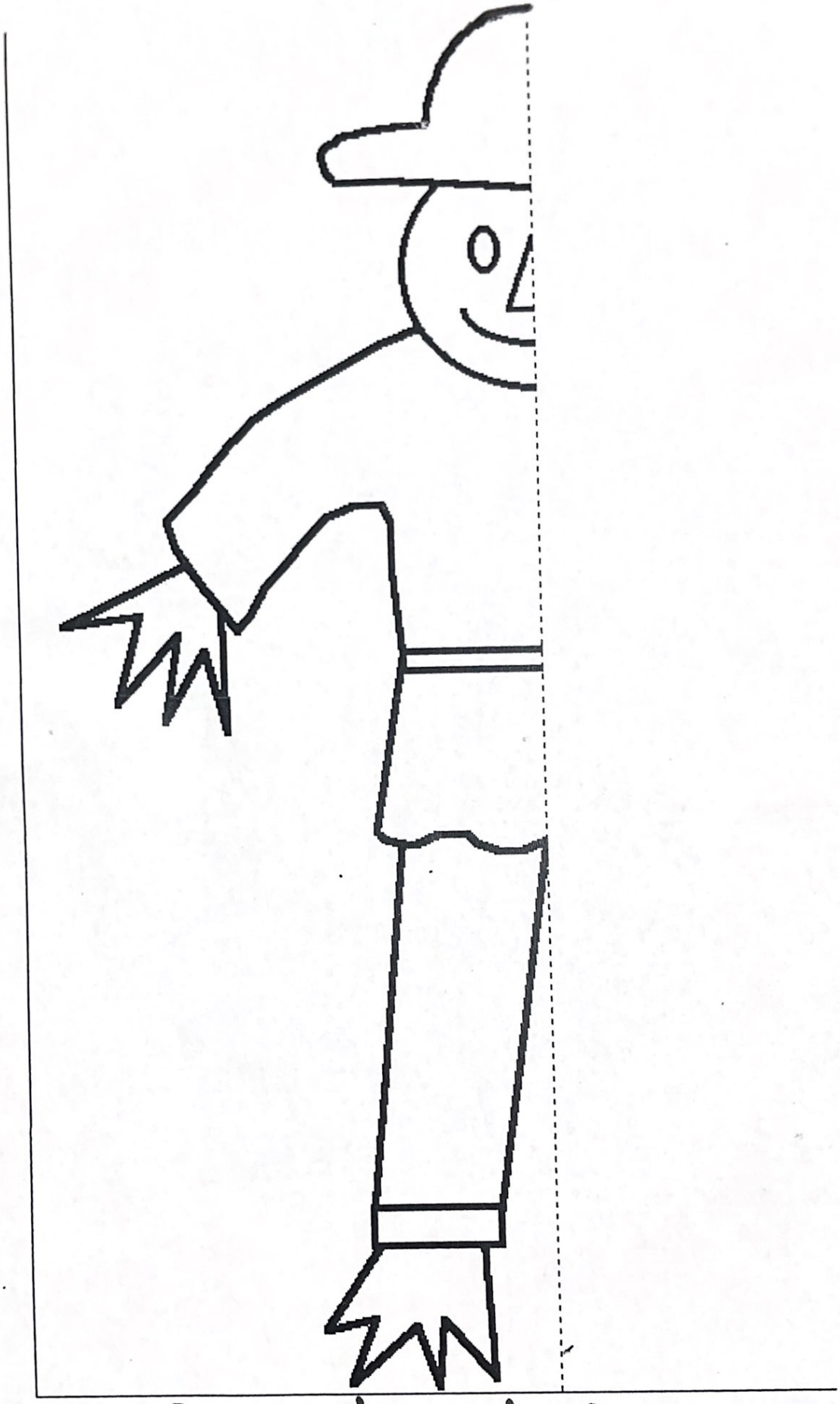

Symmetrical Scarecrow