P66

Name_____ Date _____

Adding

Count each set of objects on each line and write it.
Add them and write the sum in the box

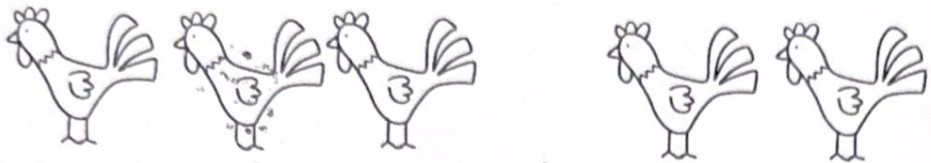

_____ + _____ = _____

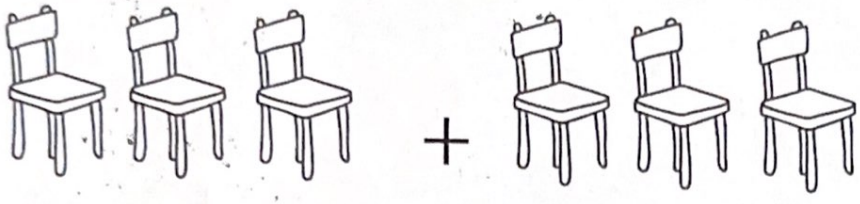

_____ + _____ = _____

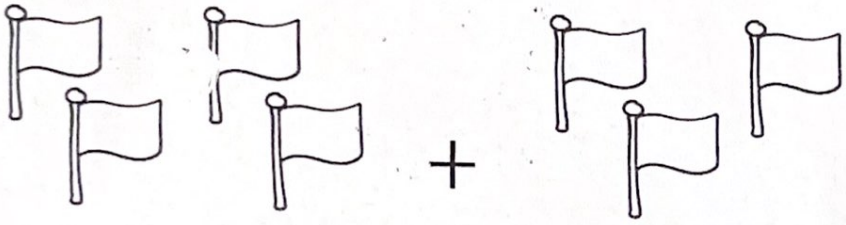

_____ + _____ = _____

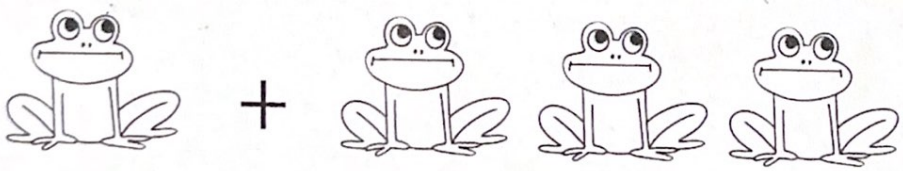

_____ + _____ = _____

Name: _____

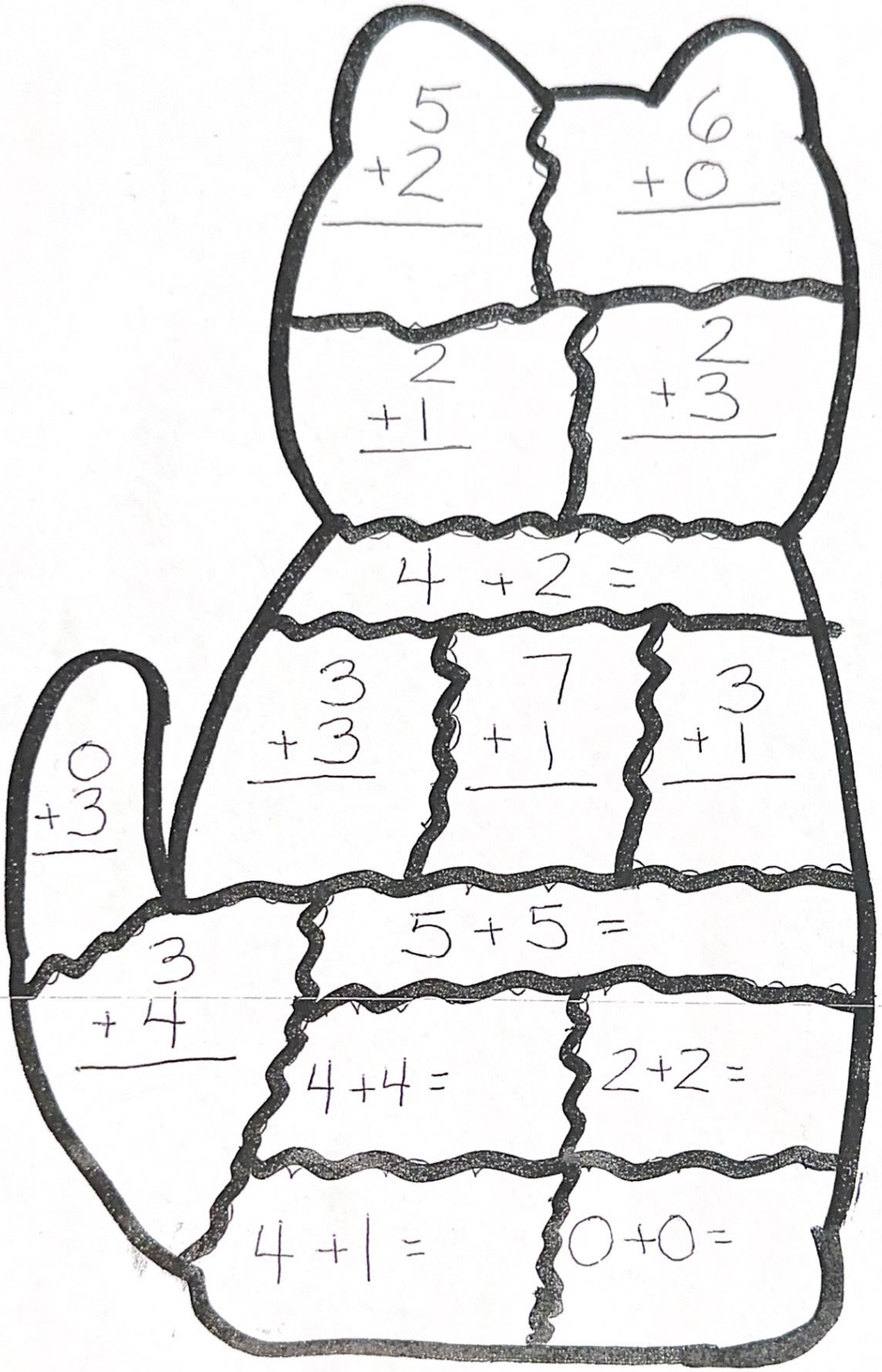

green 9

Parts of a Plant

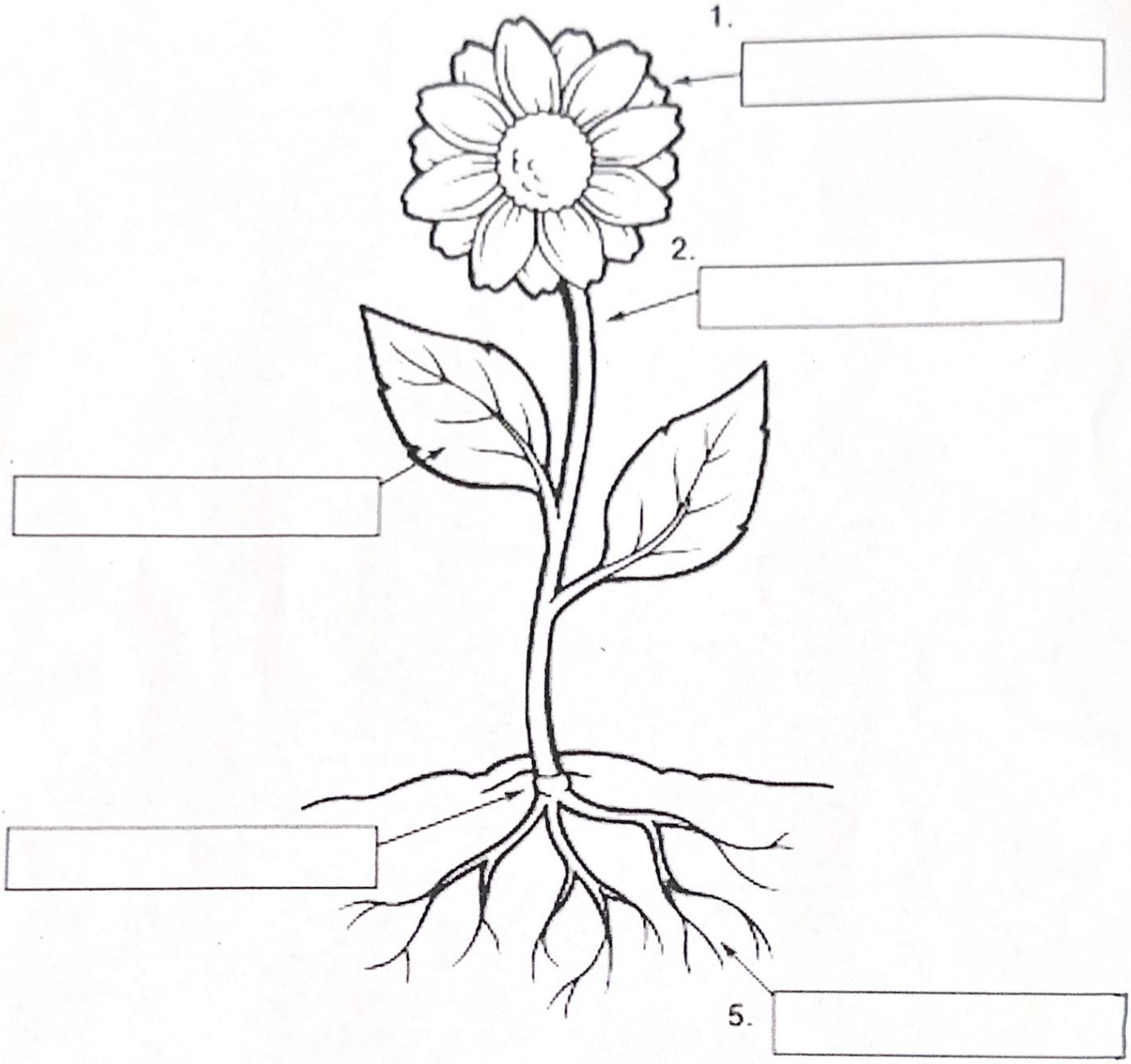

rections: Cut out the word cards below. Glue them in the correct places so
e parts of the plant are labeled.

roots | leaf | stem

flower | seed

Name _____ Date _____ green 9

Can you label the parts of a tree?

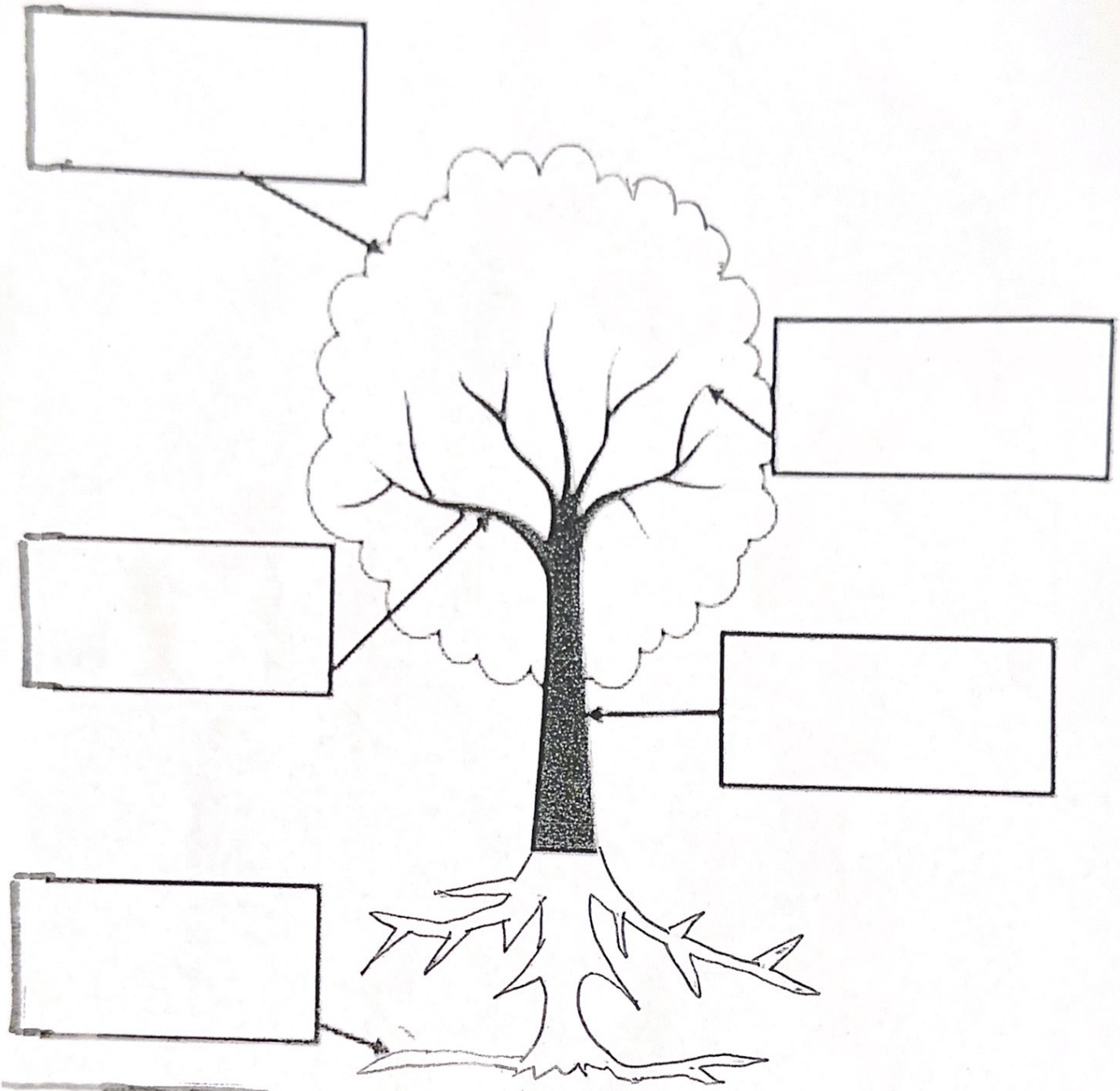

branch	twig	leaves	trunk
			roots

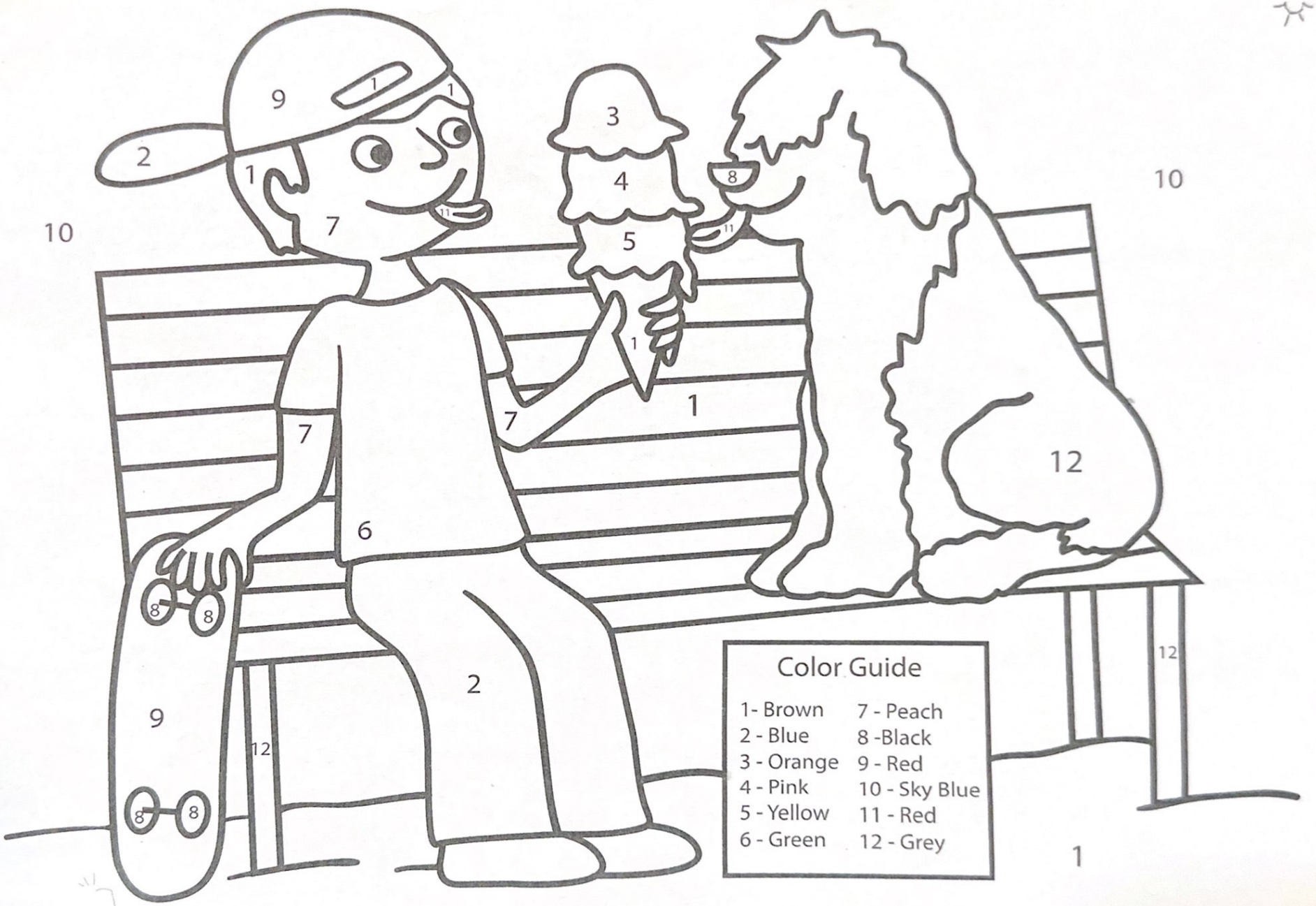

education
Copyright © 2010-2011 by Education.com
More worksheets at www.education.com/worksheets

Name: _____

Color By Number

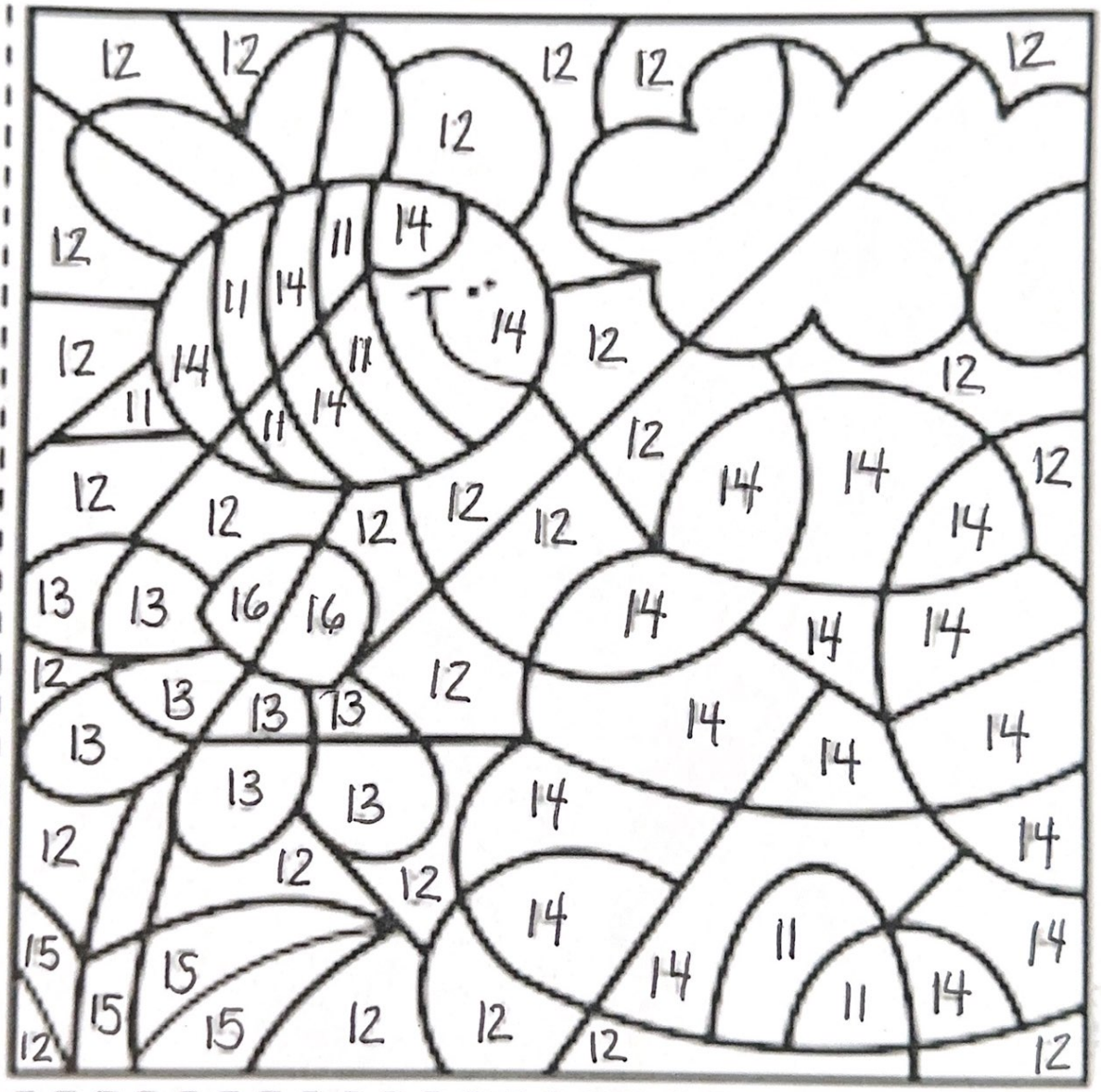

black	11	blue	12	pink	13
yellow	14	green	15	orange	16