Name → Write 4 more on each line.

Name →

* not 3 ← no loops or 3

3

* not 4 ← line missing, not 4 or 4

4

* not 5 or 5

5

* not 6 or 6

6

NAME _____

Lesson 1.15
COUNTING 8 THROUGH 10

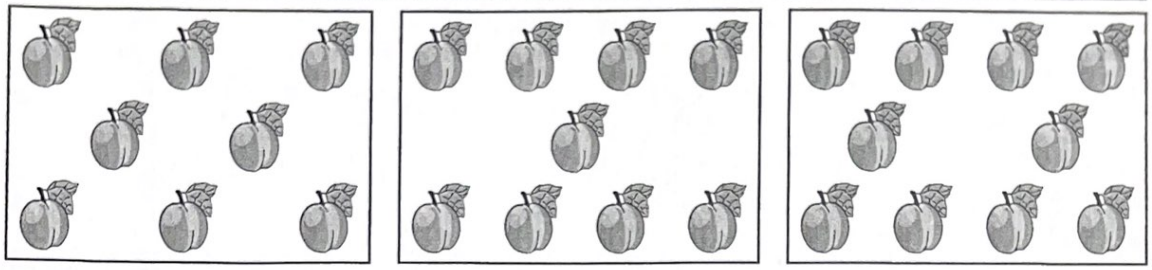

eight 8

nine 9

ten 10

Circle the number.

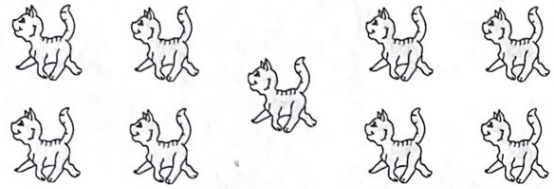

8 9 10

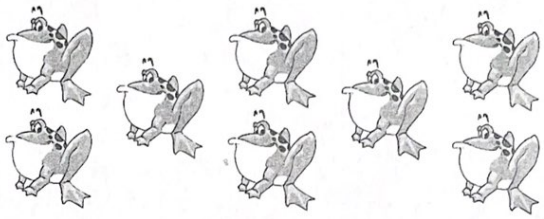

8 9 10

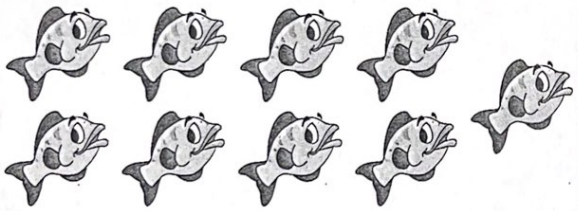

8 9 10

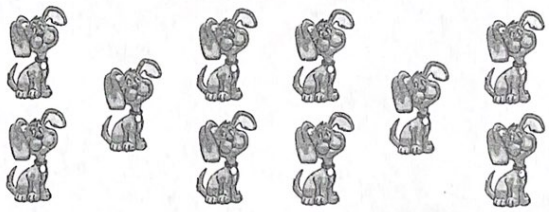

8 9 10

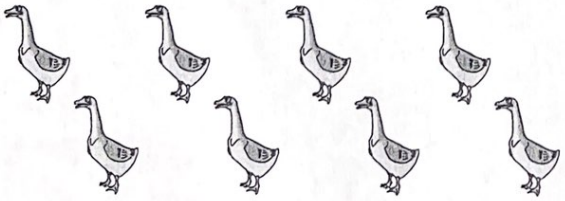

8 9 10

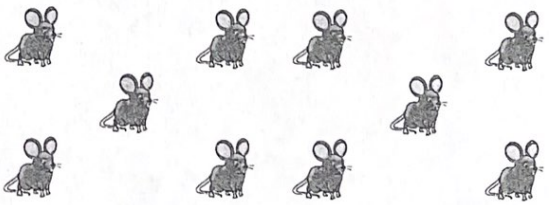

8 9 10

NAME _____

Lesson 1.16
COUNTING AND WRITING 0 THROUGH 10

Count how many. Write the number.

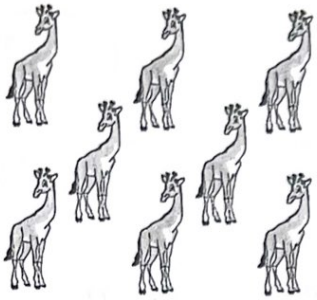

8

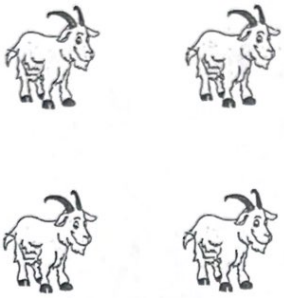

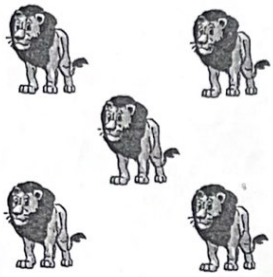

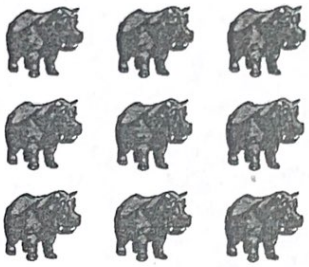

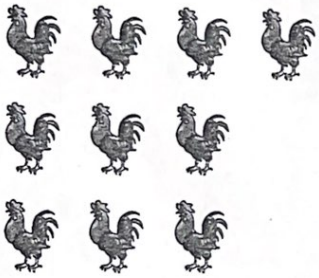

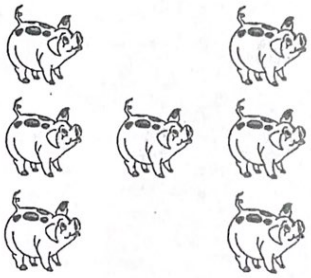

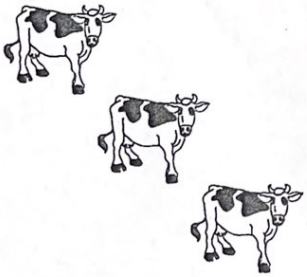

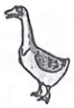

NAME _____

Lesson 1.16
COUNTING AND WRITING 0 THROUGH 10

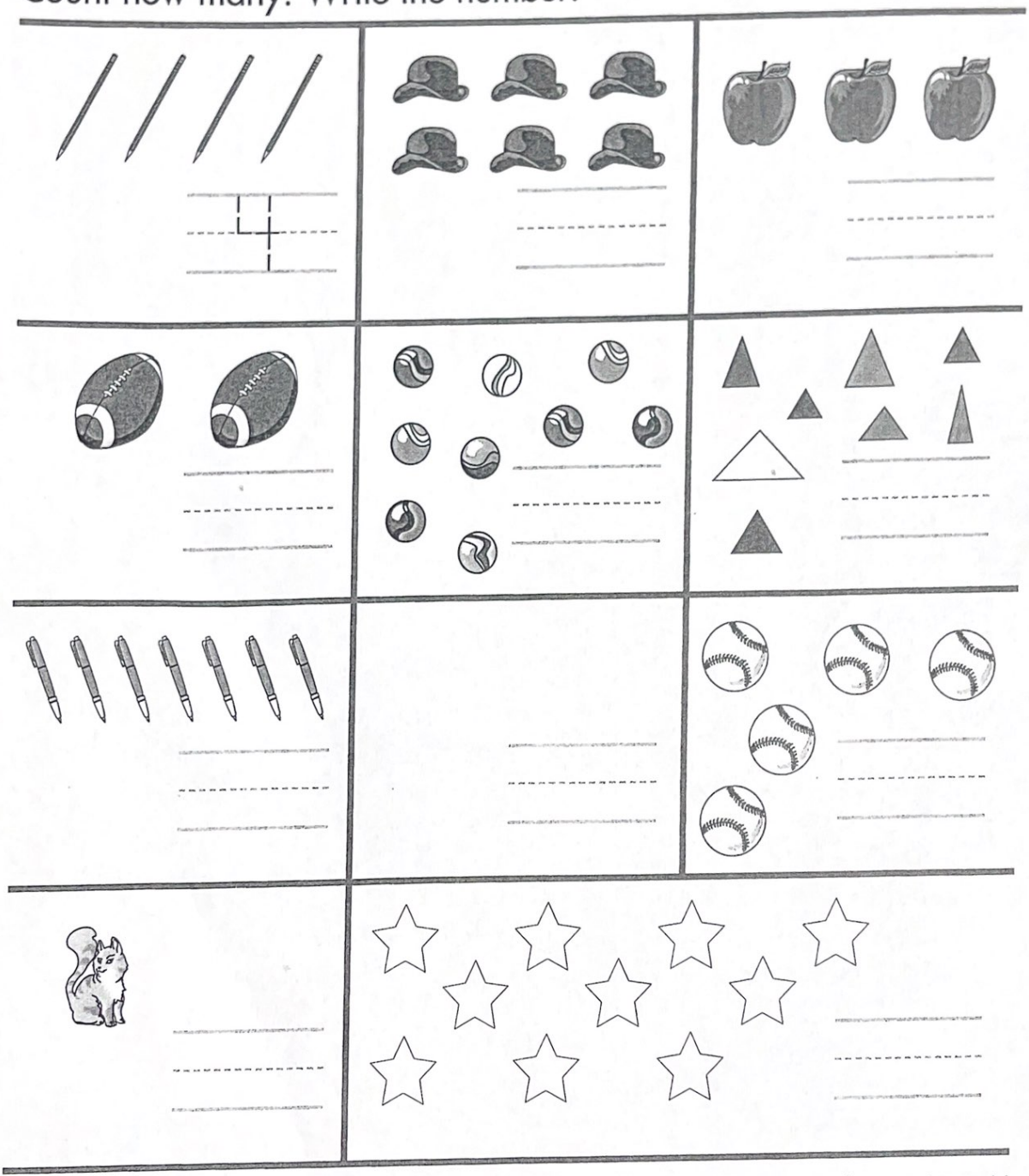

Count how many. Write the number.

NAME _____

Lesson 1.16
COUNTING AND WRITING 0 THROUGH 10

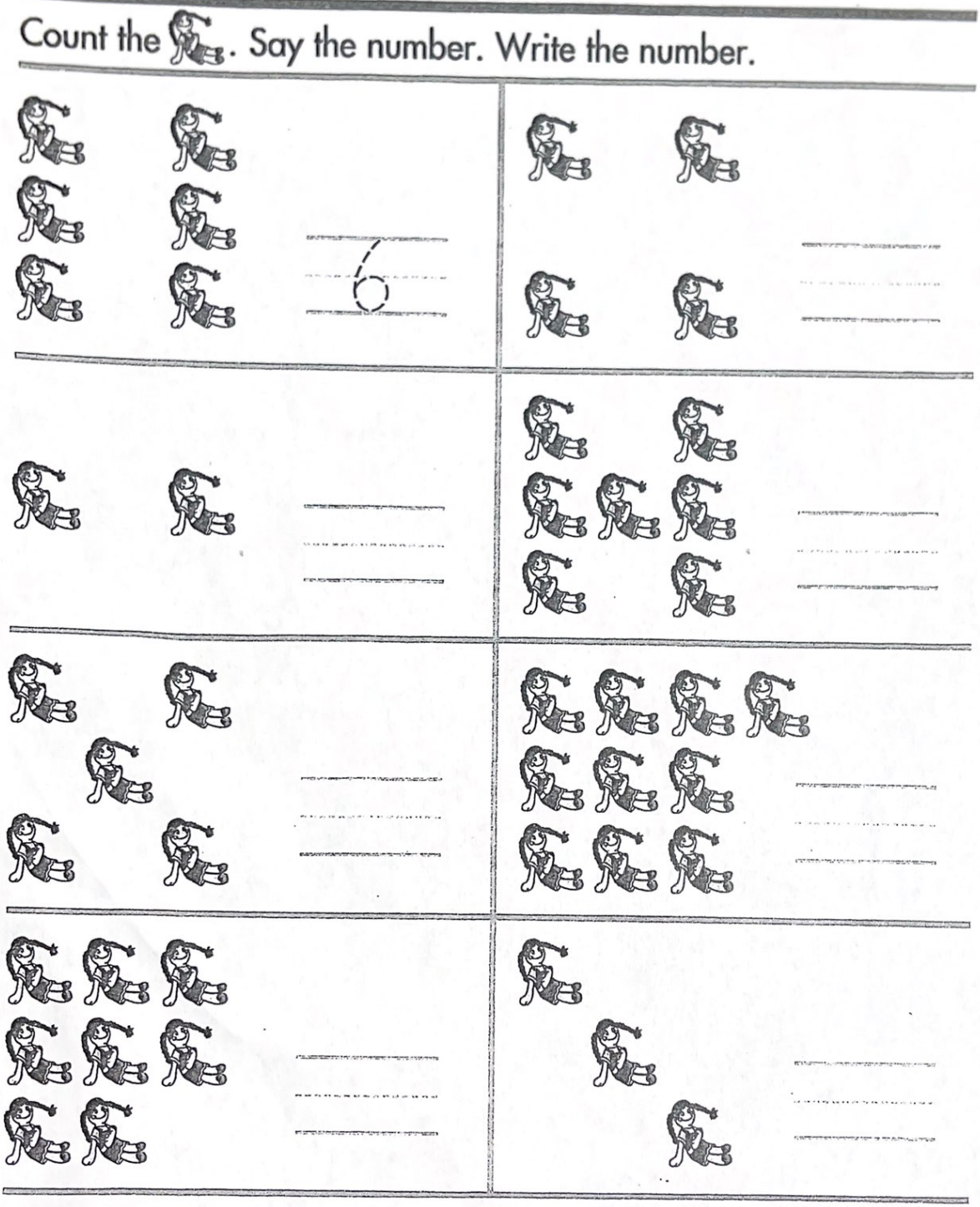

Count the . Say the number. Write the number.